Please write clearly in block capitals.

Centre number | | | | | | Candidate number | | | | |

Surname _____

Forename(s) _____

Candidate signature _____

GCSE
COMBINED SCIENCE: TRILOGY

H

Higher Tier
Physics Paper 2H

Friday 14 June 2019 Morning Time allowed: 1 hour 15 minutes

Materials

For this paper you must have:
- a protractor
- a ruler
- a scientific calculator
- the Physics Equations Sheet (enclosed).

Instructions
- Use black ink or black ball-point pen.
- Fill in the boxes at the top of this page.
- Answer **all** questions in the spaces provided.
- Do all rough work in this book. Cross through any work you do not want to be marked.
- In all calculations, show clearly how you work out your answer.

Information
- The maximum mark for this paper is 70.
- The marks for questions are shown in brackets.
- You are expected to use a calculator where appropriate.
- You are reminded of the need for good English and clear presentation in your answers.

For Examiner's Use	
Question	Mark
1	
2	
3	
4	
5	
6	
7	
TOTAL	

Do not write outside the box

0 1

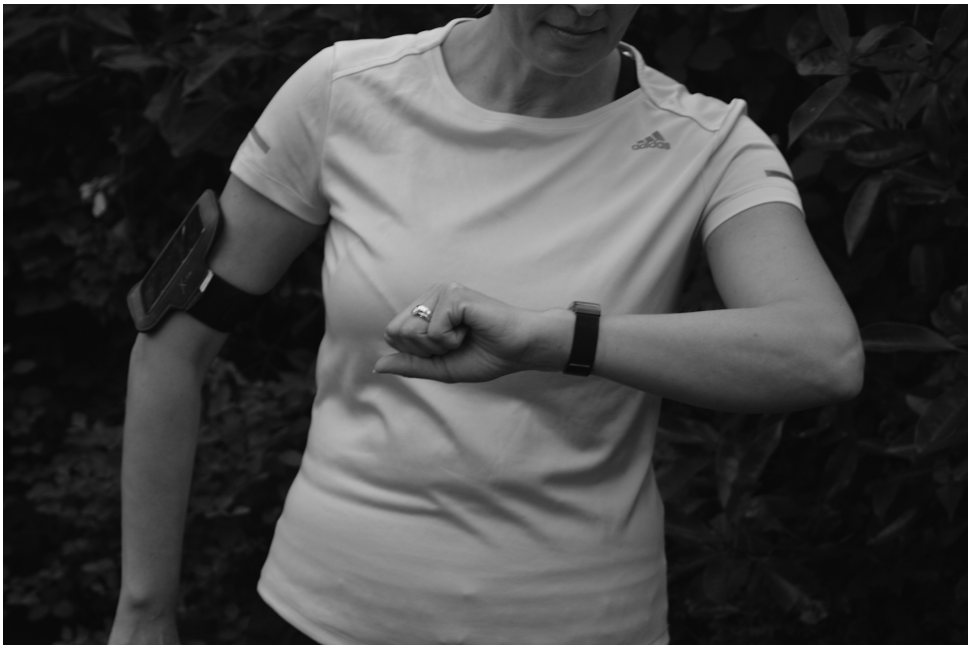

Figure 1

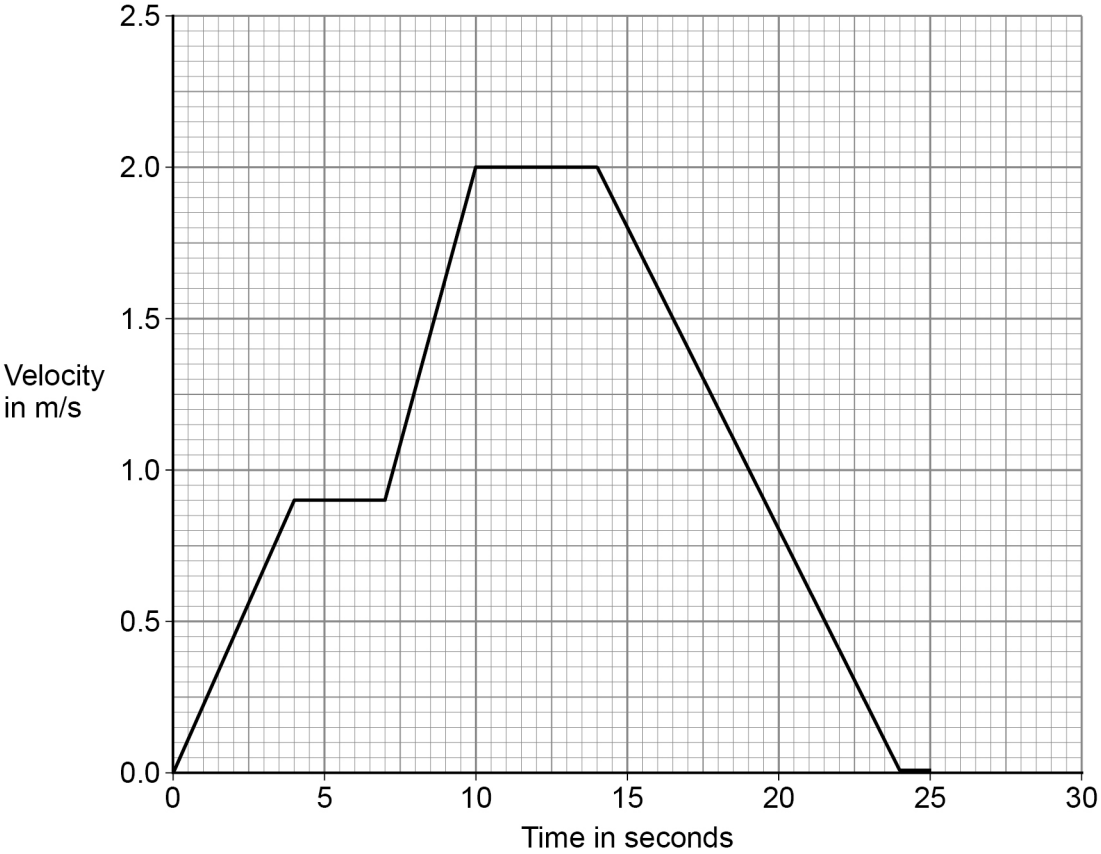

Figure 2

Figure 1 shows a runner using a smart watch and a mobile phone to monitor her run.

Figure 2 is a velocity–time graph for part of the runner's warm-up.

Do not write outside the box

0 1 . 1 Determine the total time for which the velocity of the runner was increasing.

[2 marks]

Time = _____ s

0 1 . 2 Determine the deceleration of the runner.

[2 marks]

Deceleration = _____ m/s^2

Question 1 continues on the next page

Do not write outside the box

The smart watch and mobile phone are connected to each other by a system called Bluetooth.

Bluetooth is wireless and uses electromagnetic waves for communication.

0 1 . 3 Suggest why the phone and watch being connected by a wireless system is an advantage when running.

[1 mark]

_____

_____

0 1 . 4 Write down the equation that links frequency, wave speed and wavelength.

[1 mark]

_____

0 1 . 5 The electromagnetic waves have a frequency of 2 400 000 000 Hz

The speed of electromagnetic waves is 300 000 000 m/s

Calculate the wavelength of the electromagnetic waves.

[3 marks]

_____

_____

_____

_____

_____

_____

Wavelength = _____ m

Do not write outside the box

0 1 . 6 **Table 1** shows some information about four types of Bluetooth.

Table 1

Type	Power in milliwatts	Range in metres
1	100	100
2	2.50	10.0
3	1.00	1.00
4	0.50	0.50

Mobile phones use type **2** Bluetooth to communicate with other devices.

Suggest **two** reasons why.

[2 marks]

1 _____

_____

2 _____

_____

11

Turn over for the next question

Do not write outside the box

0 2

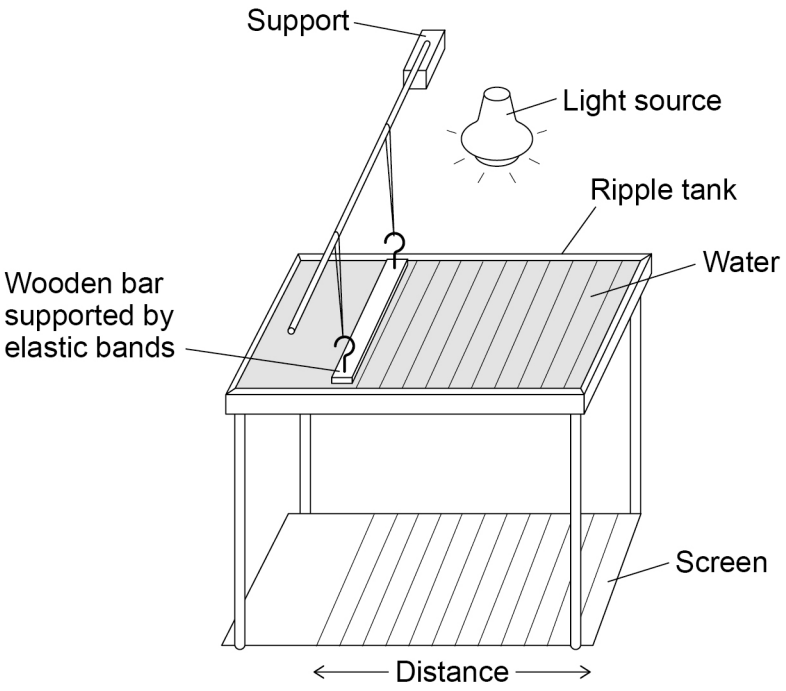

Figure 3

Figure 3 shows the equipment a teacher used to determine the speed of a water wave.

The equipment includes:

- a ripple tank filled with water
- a wooden bar that creates ripples on the surface of the water
- a light source which causes a shadow of the ripples on the screen.

0 2 . 1 Describe how equipment in **Figure 3** can be used to measure the wavelength, frequency and speed of a water wave.

[6 marks]

Do not write outside the box

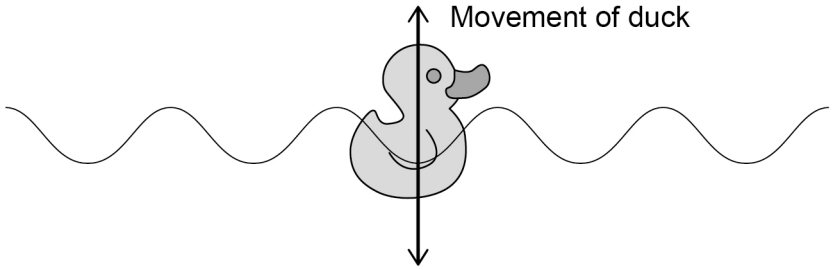

Figure 4

The teacher put a plastic duck in the ripple tank as shown in **Figure 4**.

The plastic duck moved up and down as the waves in the water passed.

0 2 . 2 How does the movement of the plastic duck in **Figure 4** demonstrate that water waves are transverse?

[1 mark]

Question 2 continues on the next page

Do not write outside the box

0 2 . 3 The teacher measured the maximum height and the minimum height of the plastic duck above the screen as the wave passed.

The teacher repeated his measurements.

Table 2 shows the teacher's measurements.

Table 2

Maximum height in mm	509	513	511
Minimum height in mm	503	498	499

Calculate the mean amplitude of the water wave.

[3 marks]

Mean amplitude = _____ mm

10

Do not write outside the box

0 3 Some quantities are scalars and some are vectors.

0 3 . 1 Which of the following quantities are scalars?

[2 marks]

Tick (✓) **two** boxes.

Displacement ☐

Distance ☐

Force ☐

Speed ☐

Velocity ☐

0 3 . 2 Give the difference between a vector quantity and a scalar quantity.

[1 mark]

_____

_____

Question 3 continues on the next page

Do not write outside the box

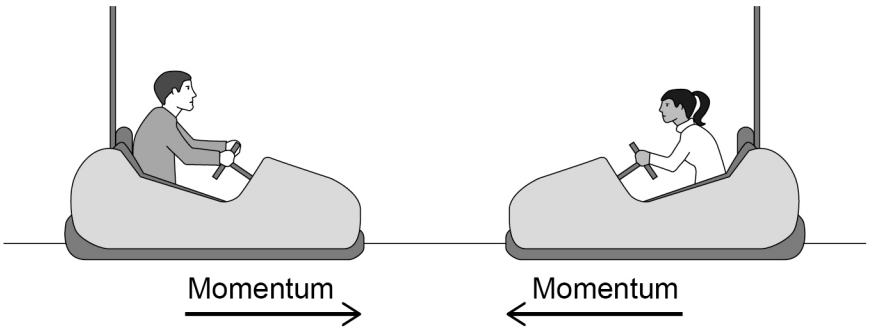

Figure 5

Bumper cars are a fairground ride and are designed to bump into each other.

Figure 5 shows two bumper cars moving towards each other.

The momentum of each bumper car is shown by an arrow.

0 3 . 3 Give **two** factors that affect the momentum of each bumper car.

[2 marks]

1 _____

2 _____

0 3 . 4 The bumper cars crash into each other and stop.

Explain why both bumper cars stop after the crash.

[4 marks]

_____

_____

_____

_____

_____

_____

_____

_____

9

Do not write outside the box

0 4

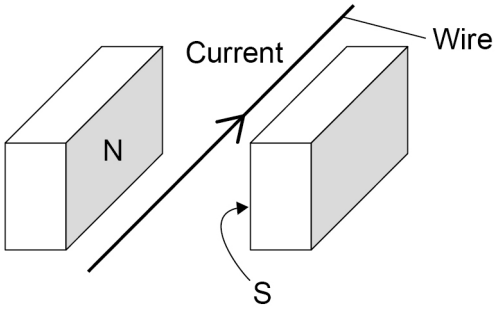

Figure 6

Figure 6 shows a wire in a magnetic field.

The direction of the current in the wire is shown.

0 4 . 1 There is a force on the wire due to the current in the magnetic field.

In which direction is the force on the wire?

[1 mark]

Tick (✓) **one** box.

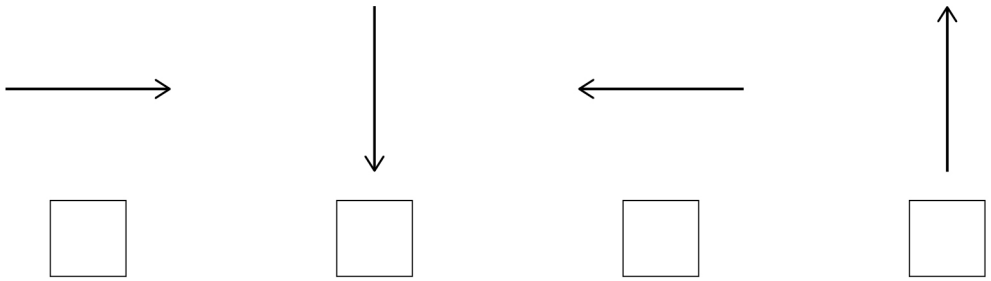

0 4 . 2 Give **two** ways that the direction of the force on the wire could be reversed.

[2 marks]

1 _____

2 _____

Question 4 continues on the next page

Do not write outside the box

0 4 . 3 The length of the wire in the magnetic field is 0.050 m

The force on the wire is 0.072 N

magnetic flux density = 360 mT

Calculate the current in the wire.

Use the Physics Equations Sheet.

[4 marks]

Current = _____ A

Do not write outside the box

0 4 . 4

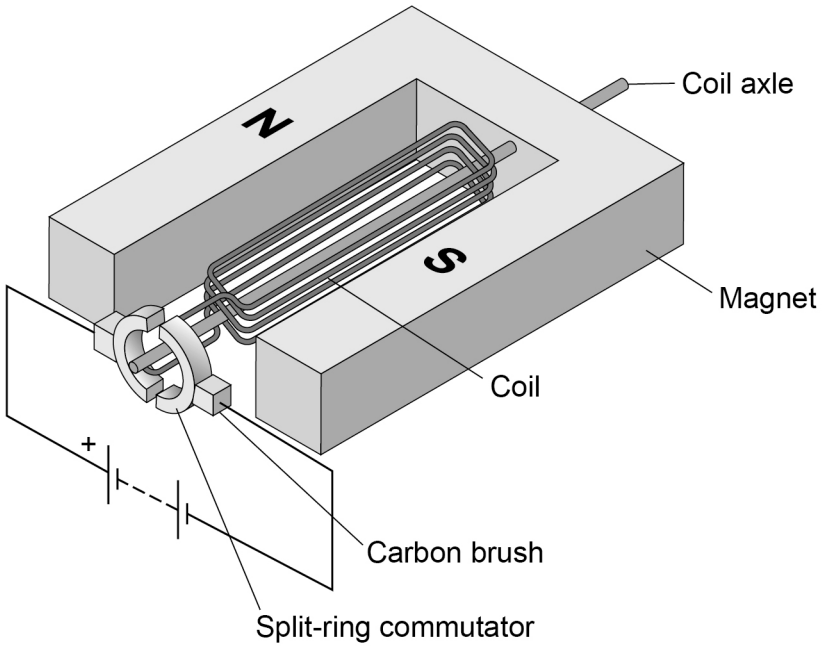

Figure 7

Figure 7 shows a simple motor.

Explain why the coil rotates when there is a current in the coil.

[4 marks]

11

Turn over for the next question

Do not write outside the box

0 5

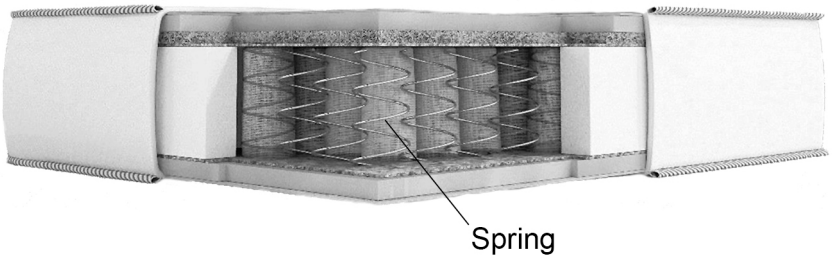

Figure 8

Figure 8 shows some springs inside a mattress.

0 5 . 1 Which proportionality is true when a force is applied to a spring?

[1 mark]

Tick (✓) **one** box.

Force ∝ energy stored ☐

Force ∝ extension ☐

Force ∝ length ☐

Force ∝ spring constant ☐

Do not write outside the box

A mattress contains 1200 identical springs.

A person lies on the mattress and the springs compress.

The mean force on each spring in the mattress is 0.49 N

0 5 . 2 Calculate the mass of the person.

gravitational field strength = 9.8 N/kg

[4 marks]

Mass = _____ kg

Question 5 continues on the next page

Do not write outside the box

0 5 . 3 The mean compression of each spring is 3.5×10^{-3} m

Calculate the spring constant of each spring in the mattress.

Give the unit.

[4 marks]

Spring constant = _____

Unit = _____

0 5 . 4 For a given force, different springs compress by different amounts.

Explain what property of the springs would make the mattress soft.

[2 marks]

11

Do not write outside the box

0 6

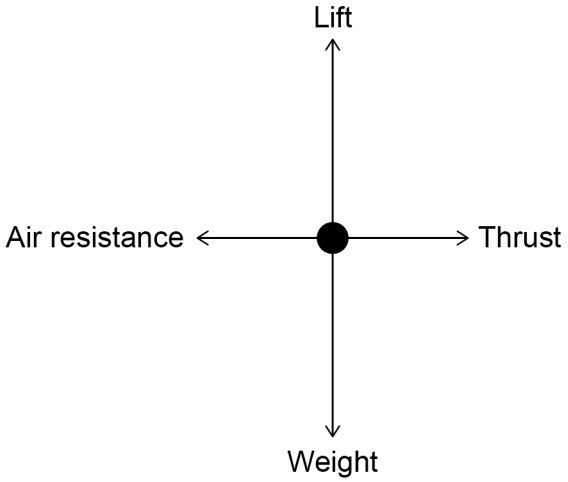

Figure 9

Figure 9 shows a free body diagram for an aeroplane flying at a constant speed and at a constant height.

The speed of the aeroplane is much greater than the speed at which the aeroplane lands.

0 6 . 1 Explain how the forces need to change so the aeroplane can land.

[4 marks]

Question 6 continues on the next page

Do not write outside the box

0 6 . 2 The aeroplane lands at a speed of 80 m/s

After landing, the aeroplane takes 28 s to decelerate to a speed of 10 m/s

The mean resultant force on the aeroplane as it decelerates is 750 000 N

Calculate the mass of the aeroplane.

[5 marks]

Mass = _____ kg

9

Do not write outside the box

0 7

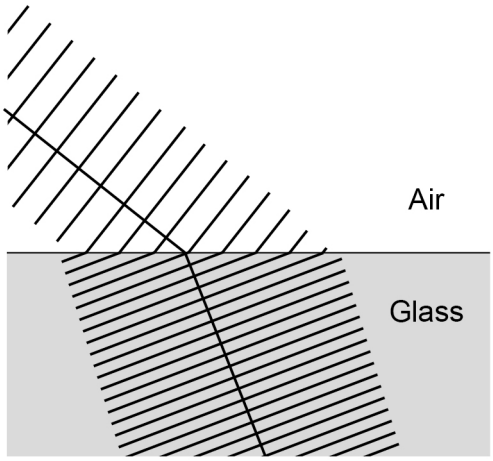

Figure 10

Wave front diagrams are used to explain why light refracts when it passes from air into glass.

0 7 . 1 Explain why the light refracts as it passes from air into glass.

[3 marks]

Question 7 continues on the next page

Do not write outside the box

0 7 . 2

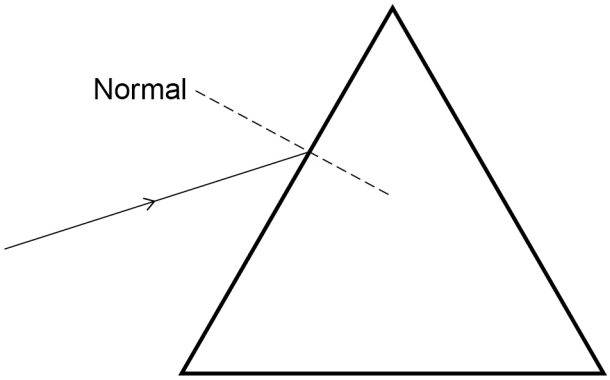

Figure 11

Figure 11 shows a ray of red light entering a glass prism.

Complete the ray diagram to show the ray emerging from the glass prism.

[3 marks]

Do not write outside the box

0 7 . 3 White light is made up of a continuous spectrum of different wavelengths that all travel at 3×10^8 m/s in air.

Rainbows are produced because different wavelengths of light travel at different speeds in water.

Figure 12 shows the speed of different wavelengths of light in water.

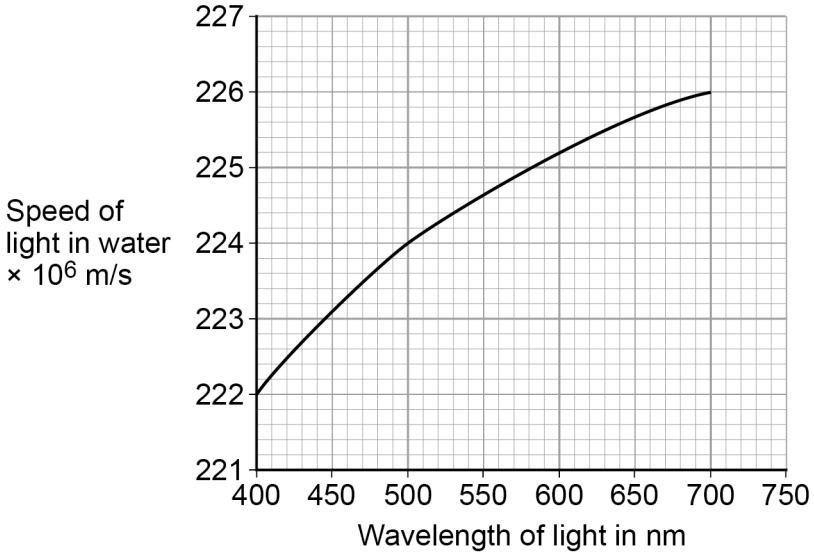

Figure 12

Explain why violet light is refracted the most as it enters water.

[3 marks]

_____

_____

_____

_____

_____

_____

9

END OF QUESTIONS

Do not write outside the box

There are no questions printed on this page

DO NOT WRITE ON THIS PAGE
ANSWER IN THE SPACES PROVIDED

Do not write outside the box

There are no questions printed on this page

DO NOT WRITE ON THIS PAGE
ANSWER IN THE SPACES PROVIDED

Do not write outside the box

There are no questions printed on this page

DO NOT WRITE ON THIS PAGE
ANSWER IN THE SPACES PROVIDED

Copyright information

For confidentiality purposes, from the November 2015 examination series, acknowledgements of third-party copyright material are published in a separate booklet rather than including them on the examination paper or support materials. This booklet is published after each examination series and is available for free download from www.aqa.org.uk after the live examination series.

Permission to reproduce all copyright material has been applied for. In some cases, efforts to contact copyright-holders may have been unsuccessful and AQA will be happy to rectify any omissions of acknowledgements. If you have any queries please contact the Copyright Team, AQA, Stag Hill House, Guildford, GU2 7XJ.

Copyright © 2019 AQA and its licensors. All rights reserved.